Name:

Date:

Addition and Subtraction

Count the objects and write the numbers. Then solve the equations.

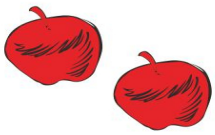

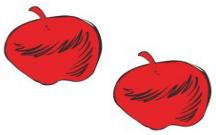

_____ + _____ = _____

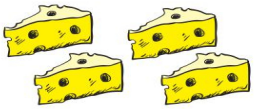

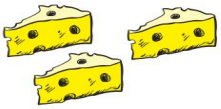

_____ + _____ = _____

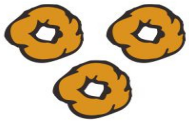

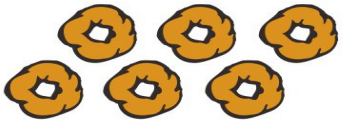

_____ − _____ = _____

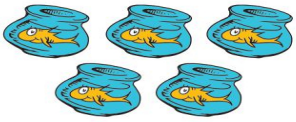

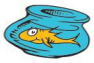

_____ − _____ = _____